Addition

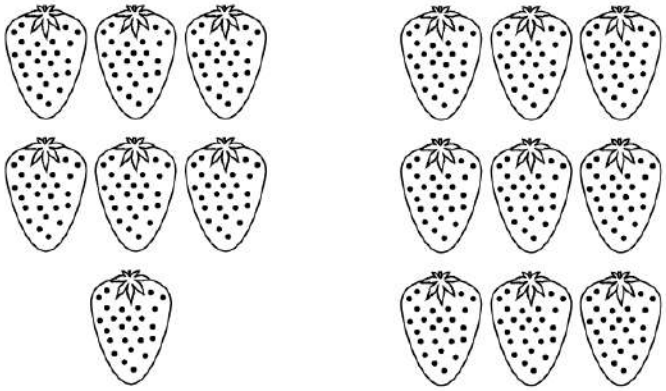

7 + 9 = ☐

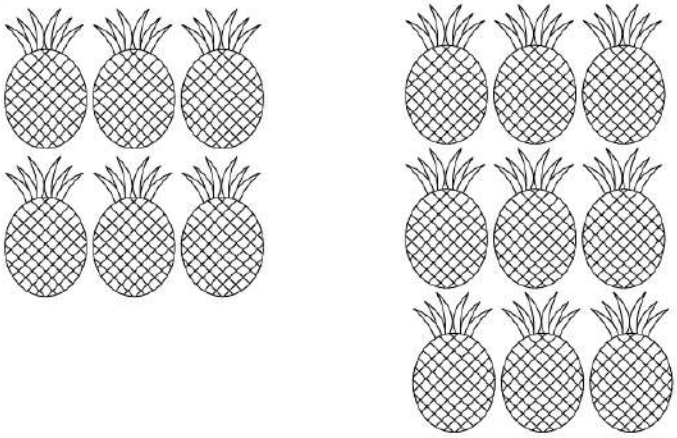

6 + 9 = ☐

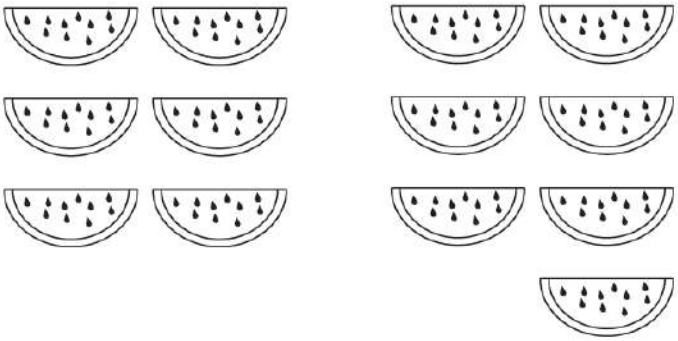

6 + 7 = ☐

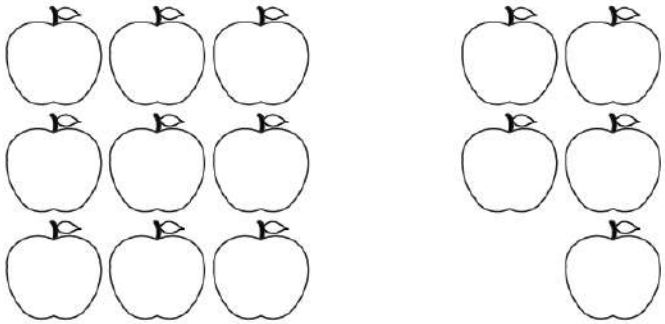

9 + 5 = ☐

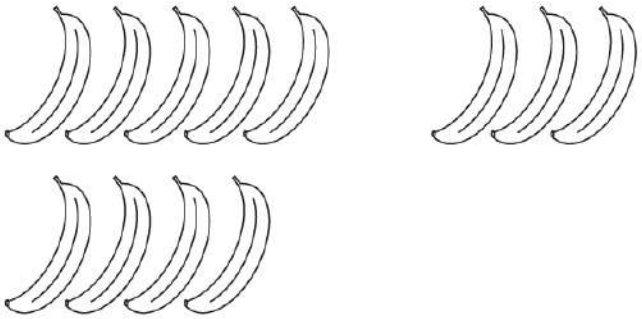

9 + 3 = ☐

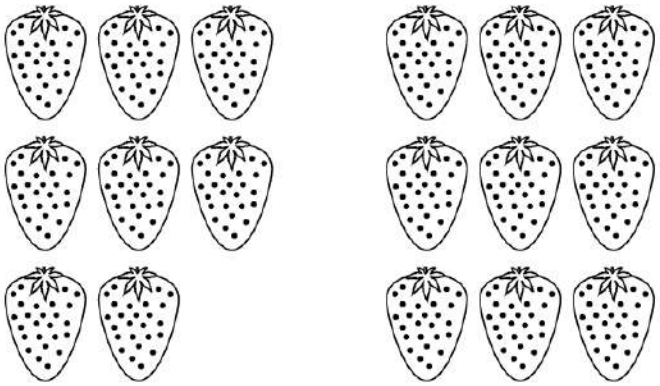

8 + 9 = ☐

Copyright © 2020 www.worksheetfun.com All rights reserved